Number Check – paper based

Question 1

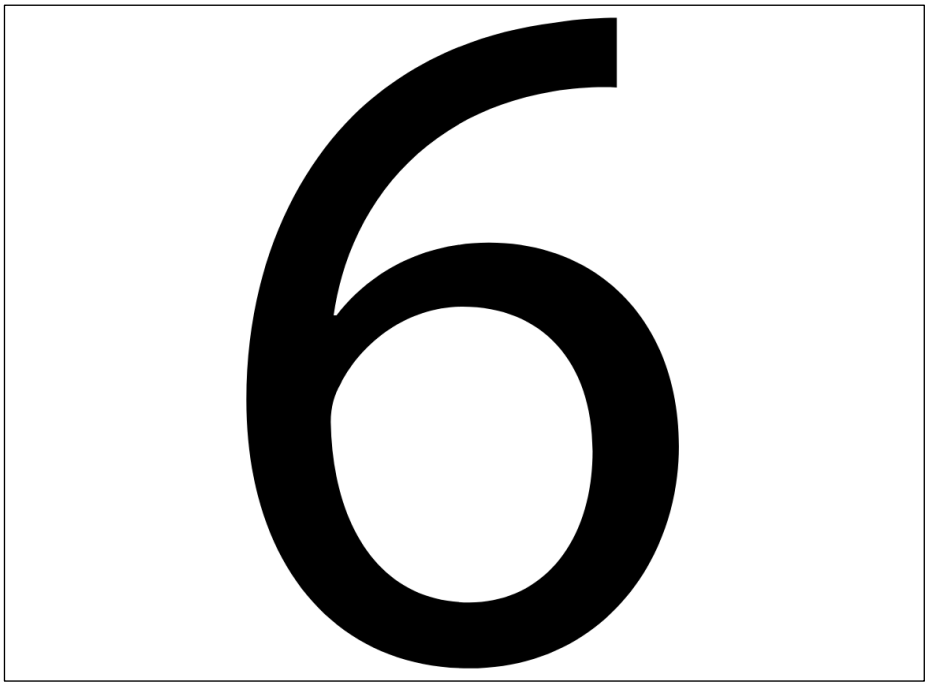

What is this number?

© 2020 Commonwealth of Australia, unless otherwise indicated. Creative Commons Attribution 4.0, unless otherwise indicated.

Question 2

What is this number?

12

© 2020 Commonwealth of Australia, unless otherwise indicated. Creative Commons Attribution 4.0, unless otherwise indicated.

Question 3

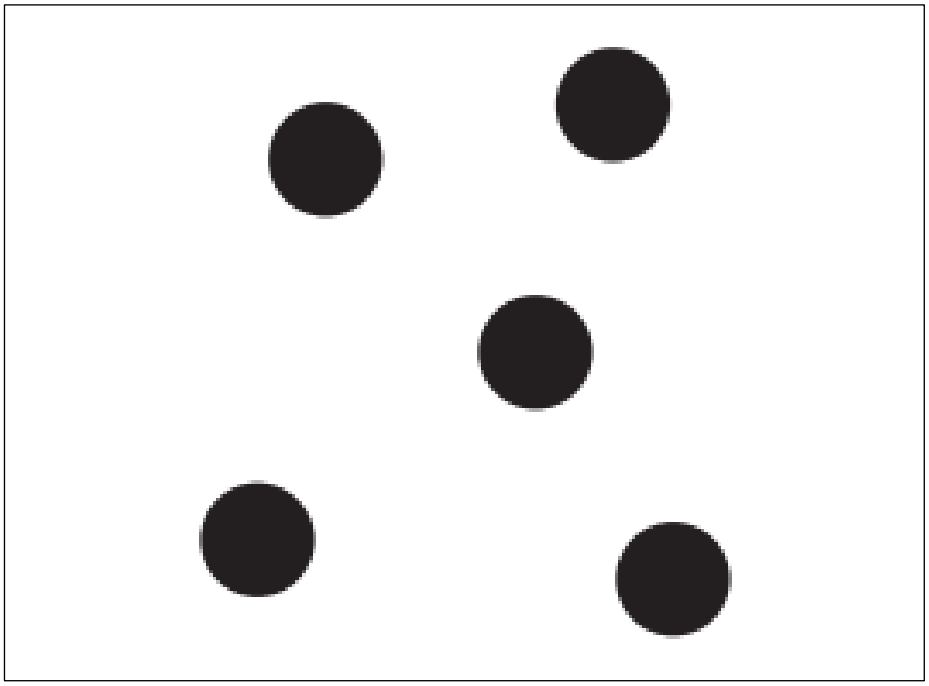

How many dots are there?

© 2020 Commonwealth of Australia, unless otherwise indicated. Creative Commons Attribution 4.0, unless otherwise indicated.

Question 4

What is the next number after 13?

13

© 2020 Commonwealth of Australia, unless otherwise indicated. Creative Commons Attribution 4.0, unless otherwise indicated.

Question 5

What number comes just before 20?

20

© 2020 Commonwealth of Australia, unless otherwise indicated. Creative Commons Attribution 4.0, unless otherwise indicated.

Question 6

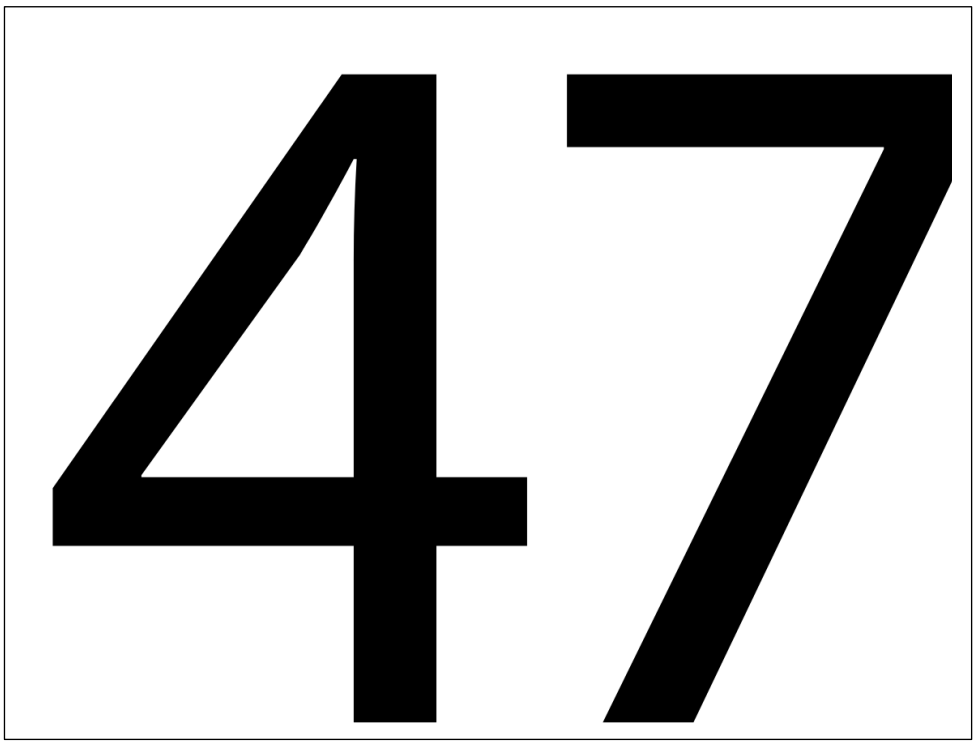

What number comes just before 47?

© 2020 Commonwealth of Australia, unless otherwise indicated. Creative Commons Attribution 4.0, unless otherwise indicated.

Question 7

Start counting from 62. I'll tell you when to stop.

© 2020 Commonwealth of Australia, unless otherwise indicated. Creative Commons Attribution 4.0, unless otherwise indicated.

Question 8

Count backwards from 23. I'll tell you when to stop.

© 2020 Commonwealth of Australia, unless otherwise indicated. Creative Commons Attribution 4.0, unless otherwise indicated.

Question 9

Get me 8 counters.

© 2020 Commonwealth of Australia, unless otherwise indicated. Creative Commons Attribution 4.0, unless otherwise indicated.

Question 10

How many counters are there altogether?

© 2020 Commonwealth of Australia, unless otherwise indicated. Creative Commons Attribution 4.0, unless otherwise indicated.

Question 11

How many counters are there altogether?

© 2020 Commonwealth of Australia, unless otherwise indicated. Creative Commons Attribution 4.0, unless otherwise indicated.

Question 12

How many are left?

© 2020 Commonwealth of Australia, unless otherwise indicated. Creative Commons Attribution 4.0, unless otherwise indicated.